General Intelligence & Reasoning Questions And Answers

Question 1.Select the related word/letters/numbers from the given alternatives:

Magazine : Editor :: Drama : ?

a. Director

b. Hero

c. Heroine

d. Painter

Ans. Director

Explanation: Magazine is editing and planned by ‘Editor’. Similarly, Drama is planned and edited by ‘Director’.

Question 2.Select the related word/letters/numbers from the given alternatives:

ACEG : IKMO :: QSUW : ?

a. YZCE

b. YACD

c. YACE

d. YBCE

Ans. YACE

Explanation: The whole series is comprised of alternate alphabet letters.

A-----(+1)------C-----(+1)------E-----(+1)------G-----(+1)------I-----(+1)------K-----(+1)------M-----(+1)------O-----(+1)------Q-----(+1)------S-----(+1)------U-----(+1)------W-----(+1)------**Y**-----(+1)------**A**-----(+1)------**C**-----(+1)------**E**;

Hence, the correct answer would be option (c.).

Question 3.Select the related word/letters/numbers from the given alternatives:

12 : 39 :: 15 : ?

a. 48

b. 52

c. 39

d. 51

Ans. 48

Explanation: (12 + 1)*3 = 39; Similarly, (15 + 1)*3 = 48;

Question 4.Find the odd word/letters/number pair from the given alternatives.

a. Torch

b. Battery

c. Candle

d. Lamp

Ans. Battery

Explanation: All except battery are used to lightening the objects or are the sources of light.

General Intelligence & Reasoning Questions And Answers

Question 5.Find the odd word/letters/number pair from the given alternatives.'

a. CA

b. FD

c. KI

d. TQ

Ans. TQ

Explanation: C -------(-1)--------A; F-------(-1)--------D; K-------(-1)--------I; T-------(-2)--------Q;

Hence, option (d.) is the correct answer.

Question 6.Find the odd word/letters/number pair from the given alternatives.

a. 73-61

b. 57-69

c. 47-59

d. 42-29

Ans. 42-29

Explanation: All except 42-29 have a difference of 12. Hence, option (d.) is the correct answer.

Question 7.Arrange the following words as per order in the dictionary.

1. Scarf 2.Scene 3.Shell 4.Survey 5.Stream

a. 1, 2, 4, 5, 3

b. 2, 4, 5, 1, 3

c. 3, 1, 2, 5, 4

d. 1, 2, 3, 5, 4

Ans. 1, 2, 3, 5, 4

Explanation: The correct order of words as per the dictionary is as follows-

Scarf > Scene > Shell > Stream > Survey;

Question 8.A series is given, with one term missing. Choose the correct alternative from the given ones that will complete the series.

DCB, HGF, ? , PON

a. LKJ

b. QRO

c. SUM

d. XZY

Ans. LKJ

Explanation: DCB ----------(+4)(+4)(+4)--------HGF;

HGF----------(+4)(+4)(+4)--------LKJ;

General Intelligence & Reasoning Questions And Answers

LKJ----------(+4)(+4)(+4)--------PON;

Hence, option (a.) is the correct answer.

Question 9.A series is given, with one term missing. Choose the correct alternative from the given ones that will complete the series.

4, 9, 16, 25, 36, ?

a. 49

b. 56

c. 21

d. 94

Ans. 49

Explanation: The series is a perfect whole square of 2, 3, 4, 5, and 6. Hence, the required answer=$(7)^2$=49;

General Intelligence & Reasoning Questions And Answers

Question 10.A is D's brother. D is B's father. B&C are sisters. How is C related to A?

a. Cousin

b. Niece

c. Aunt

d. Nephew

Ans. Niece

Explanation: A is the uncle of B;

Since, B & C are sisters. Hence, C is the niece of A.

Question 11.At a college party 5 girls are sitting in a row. P is to the left of M and to the right of O. R is sitting to the right of N, but to the left of O. Who is sitting in the middle?

a. O

b. R

c. P

d. M

Ans. O

Explanation: From the figure given below, we can conclude that O is the sitting in the middle of row.

M	**P**	**O**	**R**	**N**

Question 12.From the given alternative words, select the word which cannot be formed using the letters of the given word:

CONSULTATION

a. CONSTANT

b. NATION

c. SALUTE

d. STATION

Ans. SALUTE

Explanation: The given word does not contain the alphabet 'E'. Hence, option (c.) will be the right answer.

Question 13.If S = 19, SUN = 54 and CAKE = 20 , then MISTAKE = ?

a. 78

b. 68

c. 59

d. 48

Ans. 78

Explanation: In the alphabet series, S corresponds to 19thposition and so on. Hence,

SUN = 19 + 21 + 14 = 54; CAKE = 3 +1 + 11 + 5 = 20;

General Intelligence & Reasoning Questions And Answers

MISTAKE = 13 + 9 + 19 + 20 + 1 + 11 + 5 = 78;

Question 14.If '+' stands for multiplication, '-' stands for addition, 'x' stands for division, then what is the value of 128 + 9 - 16 x 4 = ?

a. 73

b. 256

c. 1156

d. 1352

Ans. 1156

Explanation:

= 128 + 9 - 16 x 4;

= 128 x 9 + 16 /4;

= 1152 + 4= 1156;

General Intelligence & Reasoning Questions And Answers

Question 15.In this question, some equations are solved on the basis of a certain system. On the same basis find out the correct answer from amongst the four alternatives for the unsolved equation.

6 x 2 x 9 = 269

8 x 7 x 1 = 781

4 x 1 x 3 = ?

a. 431

b. 413

c. 341

d. 143

Ans. 143

Explanation:

6	**2**	**9**	**=**	**2**	**6**	**9**

General Intelligence & Reasoning Questions And Answers

8	**7**	**1**	**=**	**7**	**8**	**1**
4	**1**	**3**	**=**	**1**	**4**	**3**

Question 16.Select the missing numbers from the given alternatives

9	11	13
3	4	7
3	4	5
81	176	?

a. 143

b. 169

c. 455

d. 545

Ans. 455

Explanation: Go through the table vertically-

9 * 3 * 3 = 81;

11 * 4 * 4 = 176;

13 * 7 * 5 = 455;

Question 17.

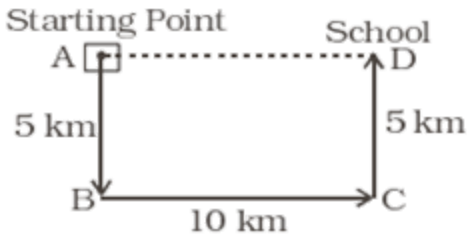

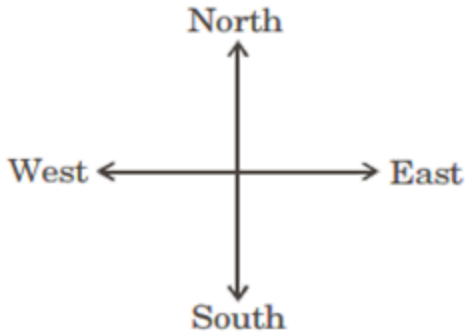

To attend an exam, Sudhir reached the school by travelling 5 km towards South, and after a sharp left turn, he travelled for about 10 km. He again made a sharp left turn and reached in front of the school by travelling 5 km more. Which direction is Sudhir's starting point from the school?

a. East

b. West

c. North

d. South

Ans. West

Explanation: It can be clearly seen that starting point is in the west direction of the school.

Question 18.Consider the given statement/s to be true and decide which of the given conclusions/assumptions can definitely be drawn from the given statement.

Statements:

1. All books are novels.

2. Some novels are poems.

General Intelligence & Reasoning Questions And Answers

Conclusions:

I. Some books are poems.

II. Some poems are novels.

a. Only conclusion I follows

b. Only conclusion II follows

c. Neither conclusion I nor conclusion II follows

d. Both conclusion I and conclusion II follow

Ans. Only conclusion II follows

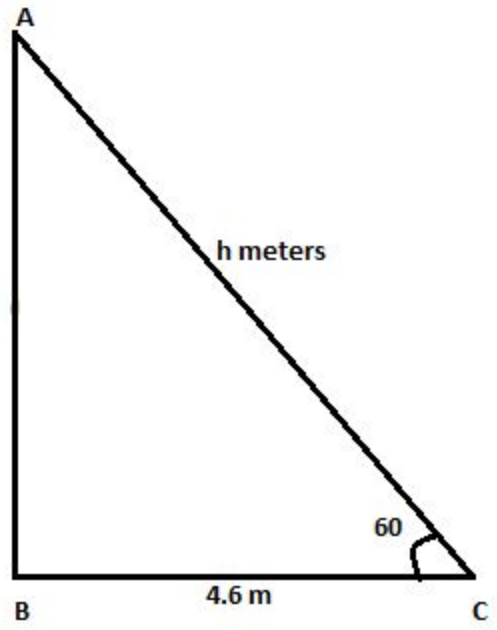

Explanation: From the following figure, we can conclude that some poems are novels. Hence, only conclusion II follows.

General Intelligence & Reasoning Questions And Answers

General Intelligence & Reasoning Questions And Answers

Question 19.

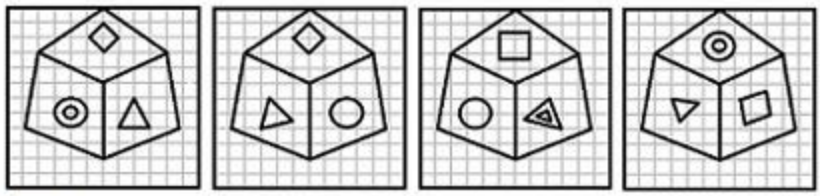

Which symbol will appear on the face opposite to the face of a circle O in the cube given below?

Options:

1)

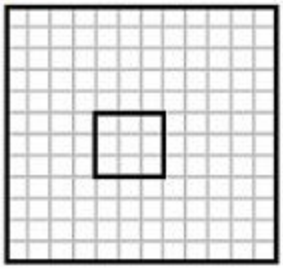

2)

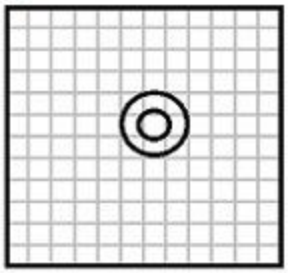

3)

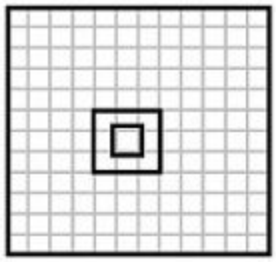

4)

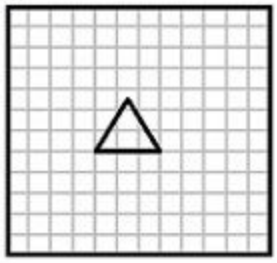

Correct Answer:

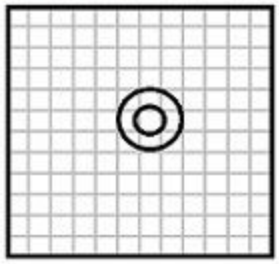

Explanation: After analyzing the figure, we can surely say that option (2.) will be the right answer.

Question 20.Which one of the following diagrams represents the relationship between Insects, Flies and Dogs?

General Intelligence & Reasoning Questions And Answers

Options:

1)

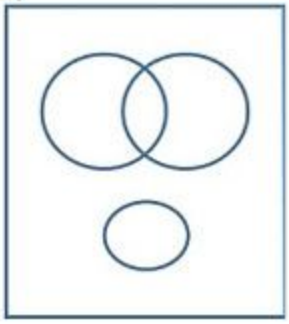

2)

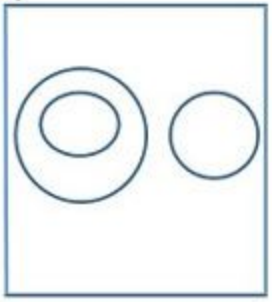

4)

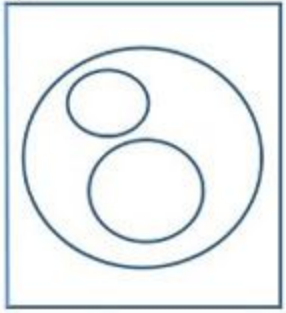

3)

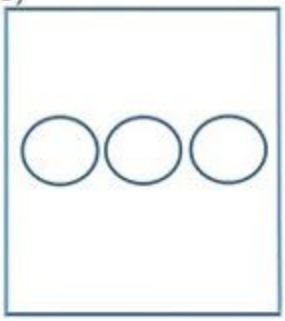

Correct Answer:

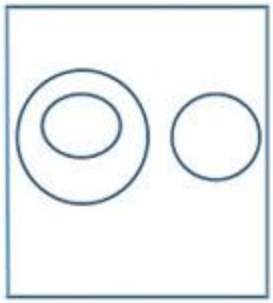

Explanation: Flies are insects. But dogs are dissimilar to this group. Hence, option (2) will be the right answer.

General Intelligence & Reasoning Questions And Answers

Question 21.

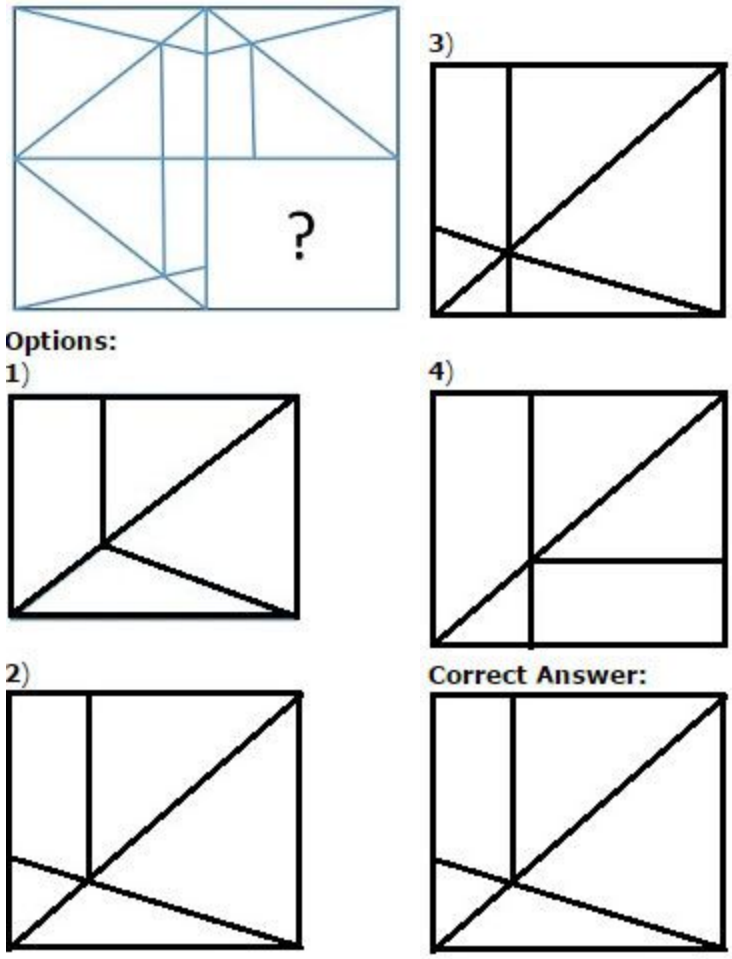

Which answer figure will complete the pattern in the question figure?

Explanation: The answer figure will be the reflection of the image given in the second quadrant. Hence, option(2.) will be the right answer.

General Intelligence & Reasoning Questions And Answers

Question 22.

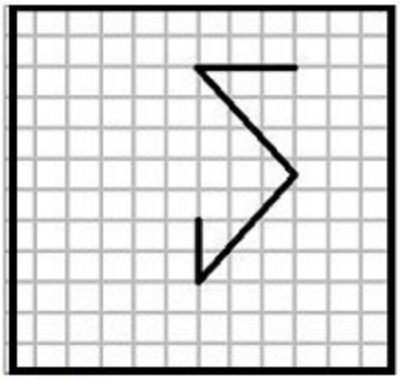

From the given answer figures, select the one in which the question figure is hidden.

Options:

1)

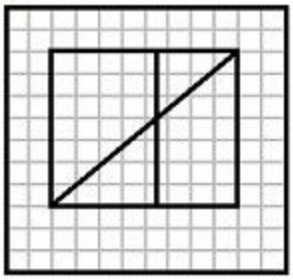

2)

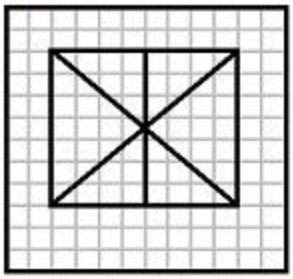

3)

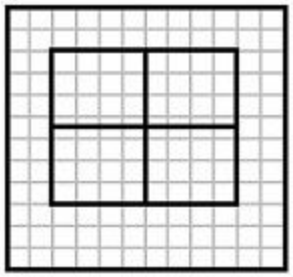

4)

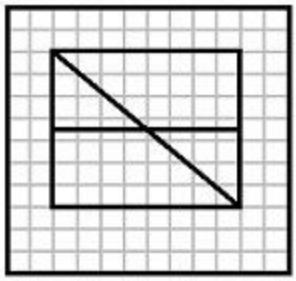

Correct Answer:

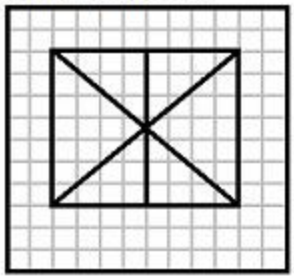

General Intelligence & Reasoning Questions And Answers

Explanation: Superimpose the problem figure on each option's image. Hence, option (2.) will be the right answer.

Question 23.

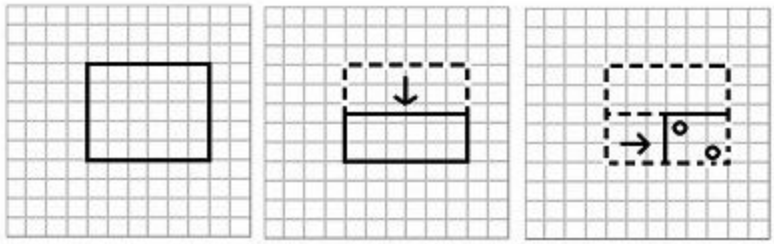

A piece of paper is folded and cut as shown below in the question figures. From the given answer figures, indicate how it will appear when opened.

Options:

1)

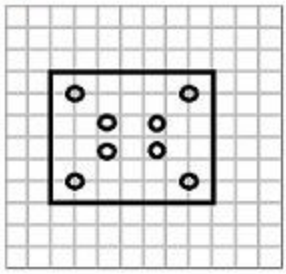

2)

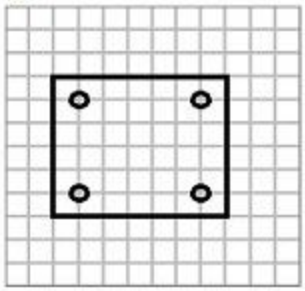

3)

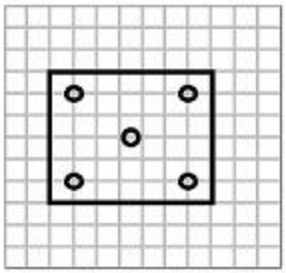

4)

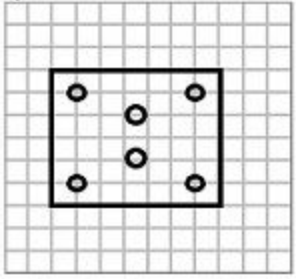

Correct Answer:

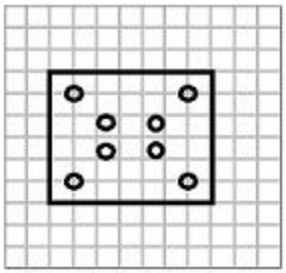

Explanation: If you reverse the punching process, then you will find that the right answer will be option (1).

Question 24.

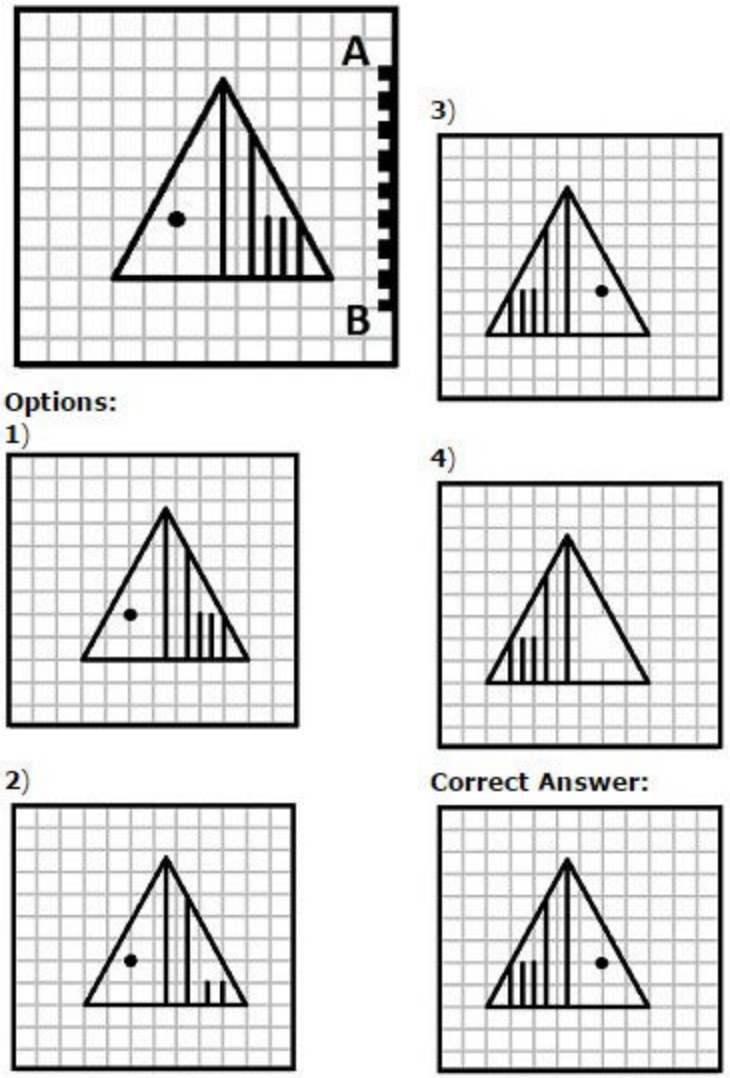

Which of the answer figure is exactly the mirror image of the given figure, when the mirror is held on the line AB?

General Intelligence & Reasoning Questions And Answers

Explanation: in mirror image, object is inverted by 180 degrees. Hence, option (3.) is the correct answer.

Question 25.In the question, a word is represented by only one set of numbers as given in any one of the alternatives. The sets of numbers given in the alternatives

General Intelligence & Reasoning Questions And Answers

are represented by two classes of alphabets as in two matrices given below. The columns and rows of Matrix I are numbered from 0 to 4 and that of Matrix II are numbered from 5 to 9. A letter from these matrices can be represented first by its row and next by its column, e.g., 'L' can be represented by 12, 24 etc., and 'R' can be represented by 55, 67 etc. Similarly you have to identify the set for the word 'SENT'

MATRIX I

	0	1	2	3	4
0	L	E	O	S	C
1	S	C	L	E	O
2	E	O	S	C	L
3	C	L	E	O	S
4	O	S	C	L	E

MATRIX II

	5	6	7	8	9
5	R	K	U	N	T
6	N	T	R	K	U
7	K	U	N	T	R
8	T	R	K	U	N
9	U	N	T	R	K

a. 10, 20, 58, 77

b. 22, 32, 65, 78

c. 34, 44, 67, 87

d. 41, 13, 87, 68

Ans. 22, 32, 65, 78

Explanation: Let us find all coding of the word SENT.

S= 03, 10, 22, 34, 41;

E= 01, 13, 20, 32, 44;

N= 58, 65, 77, 89, 96;

T= 59, 66, 78, 85, 97;

Hence, the correct answer among the given options will be option (b).